No. 1

Captains of pleasure fishing boats

Practice Exam with answers – no. 1

Plato.is is a website for those who want to study the requirements of knowledge that the Icelandic Maritime Administration makes for captains of pleasure fishing boats on Icelandic waters. It is made by the Centre for Lifelong Learning in the Westfjords in cooperation with the Icelandic Maritime Administration and practicing boat rentals.

Guðbjörn Páll Sölvason
Fræðslumiðstöð Vestfjarða

plato VEFNÁMSKEIÐ

Each question shall be answered by putting a cross (X) in front of the best answer.

Navigation Rules

1.

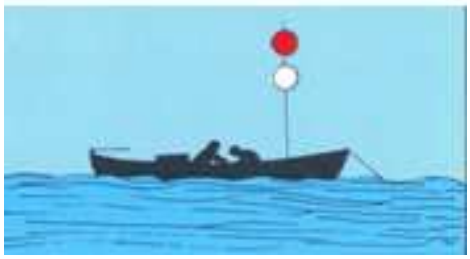

The picture here to the right shows a boat which is:

____ A) Not under command

____ B) Fishing

____ C) Loose

____ D) Lying at an anchor

2. Who is responsible that the navigation rules of the road are followed?

____ A) The engineer officer

____ B) The captain

____ C) The ship's owner

____ D) The captain and the crew

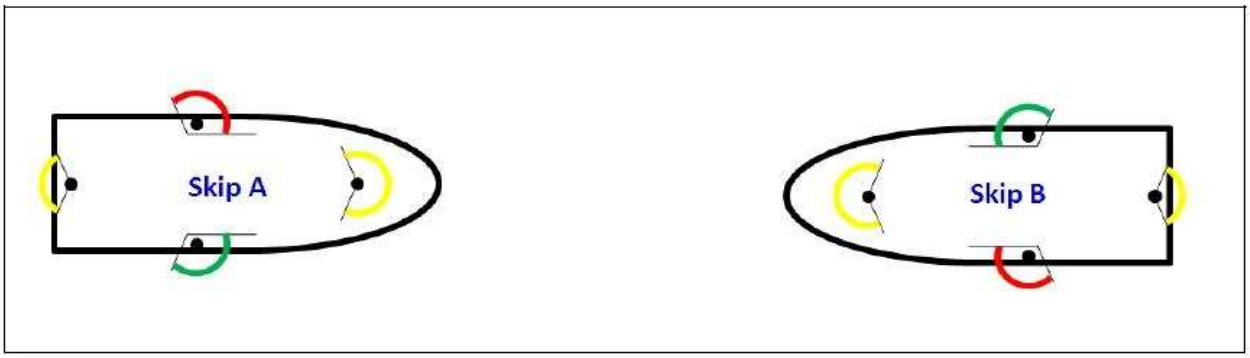

3. The site plan here above two ships are meeting head-on:

____ A) A should give way to B

____ B) B should give way by altering it's course to larboard

____ C) A should drive backwards

____ D) Both should give way by altering their course to starboard

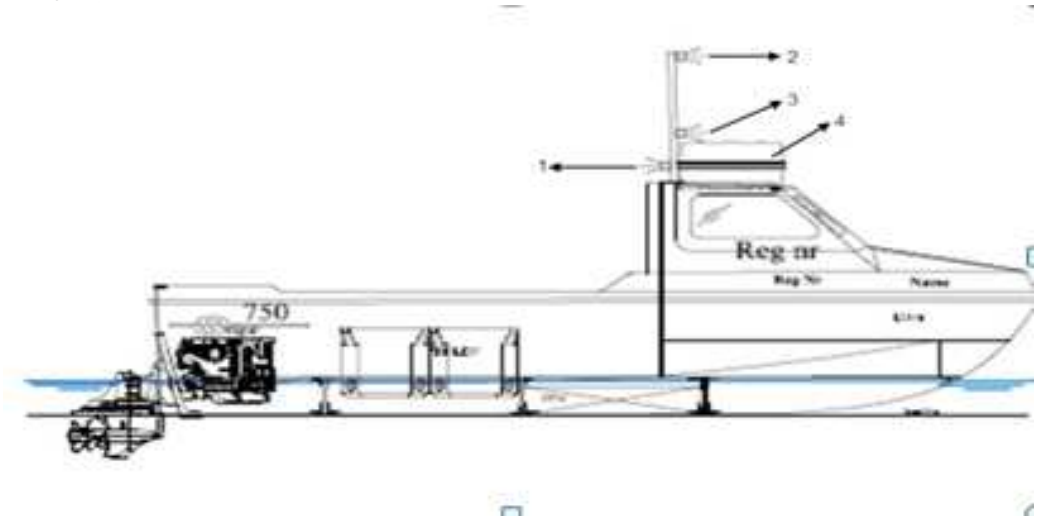

4. In the picture here above, light number 2 is:

____ A) The sidelight

____ B) The sternlight

____ C) The operating light

____ D) The masthead light

5.

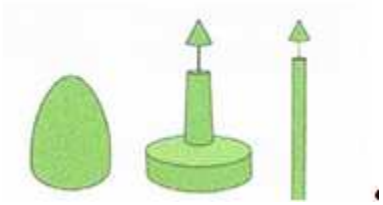

What do these symbols stand for?

____ A) Larboard lateral marks

____ B) Starboard and larboard lateral marks

____ C) Starboard lateral marks

____ D) There is no need to respect these symbols

Security

6. Channel 9 on the radiotelephone is only used to:

____ A) Announce fishing

____ B) Share weather information

____ C) Announce when the vessel leaves and enters the harbour

____ D) Announce any mishaps or accidents that may occur

7. Channel 16 on the radiotelephone is only used to:

____ A) Announce any mishaps or accidents that may occur

____ B) Announce fishing

____ C) The location of the ship

____ D) Announce when the vessel leaves and enters the harbour

8. The ship's own weight is:

____ A) It’s weight with the catch

____ B) It’s weight with the crew

____ C) It’s weight when nothing is on board

____ D) It’s weight with the fishing gear

9.

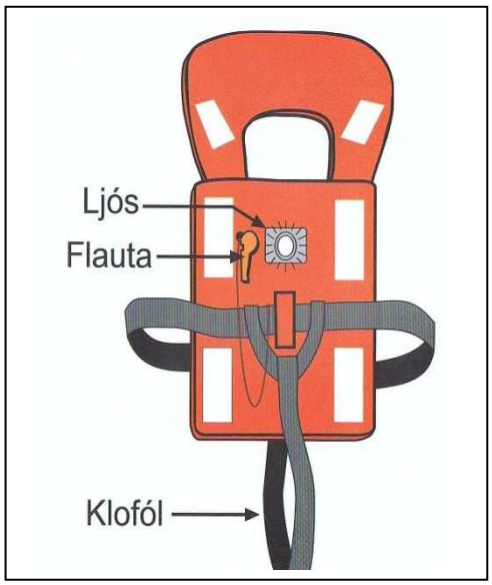

The life jacket's crotch strap is necessary because it:

____ A) Makes the life jacket stronger

____ B) Makes the life jacket more handy

____ C) Keeps the life jacket in place

____ D) Keeps the life jacket close to the body

10. What does the following stand for: Mayday in the radiotelephone; rockets and flares; the signal flag NC?

____ A) These are all international distress signals at sea.

____ B) These are all ordinary signalling which are used to attract attention

____ C) These are all international signals for communication between ships that transport hazardous cargo

____ D) These are all international signalling between oil tankers

Navigation

11.

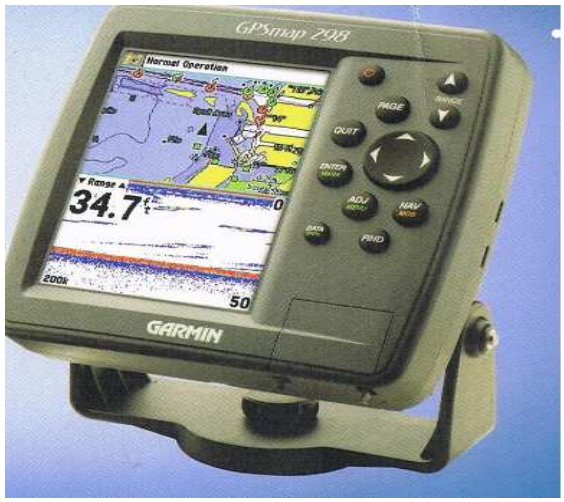

This is a picture of:

____ A) A compass

____ B) A radiotelephone

____ C) A plotter

____ D) A plotter and an echo sounder

12.

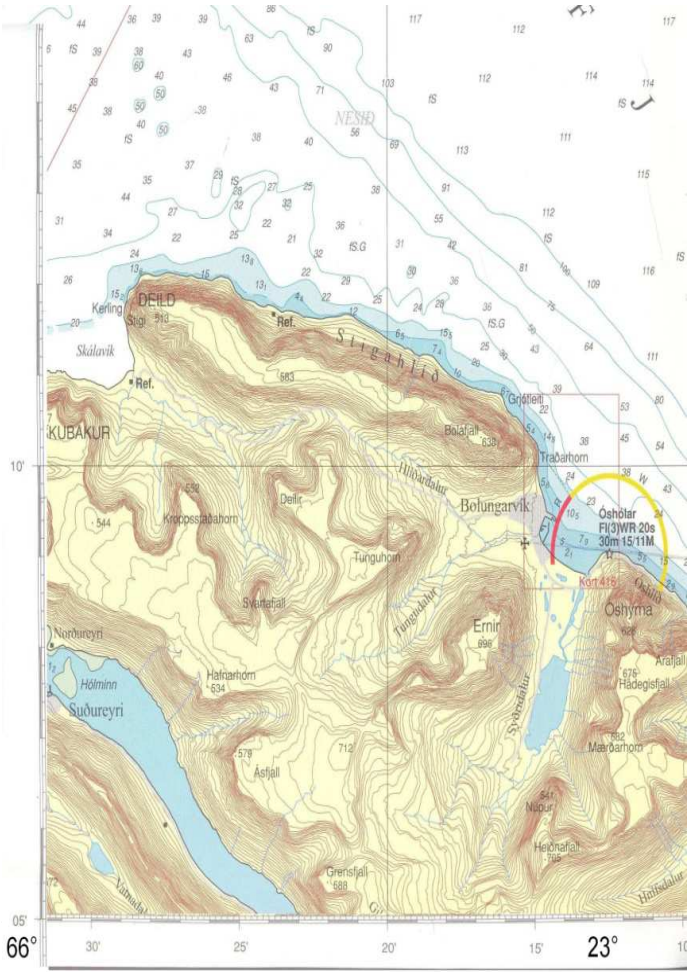

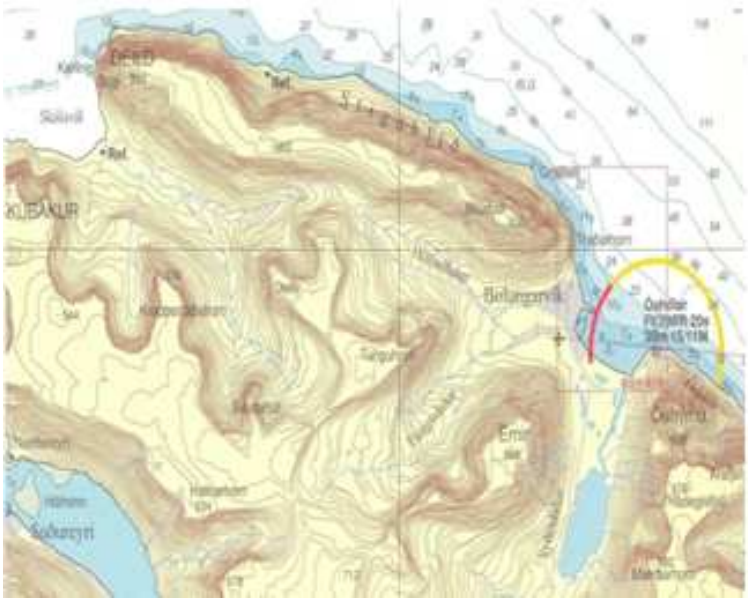

The scale on the map is used to measure:

13. The lighthouse at Óshólar is signified as Fl(3)WR 20s in the nautical chart. Which means that:

____ A) The lighthouse shows three colours, which blink every 20 seconds

____ B) The lighthouse shows two colours, white and red, which blink every 20 seconds

____ C) Each light signal lights for 3 seconds and changes every three seconds

____ D) The lighthouse shows three colours, white, red and green, which blink every 20 seconds

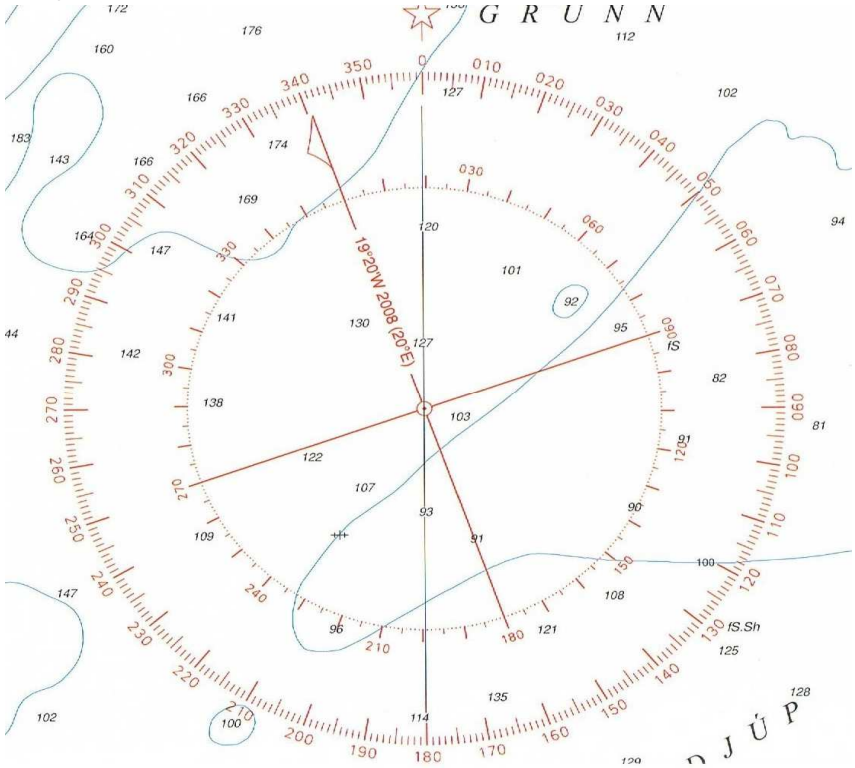

14. Westfjord banks the deviation is about:

____ A) 10,2° westerly

____ B) 10,2° easterly

____ C) 19,2° westerly

____ D) 19,2° easterly

15. If sailed 180° true course and the deviation is+ 15°, then the compass course is:

____ A) 165°

____ B) 185°

____ C) 195°

____ D) 205°

Answers:

1) B

2) D

3) D

4) D

5) C

6) C

7) A

8) C

9) C

10) A

11) D

12) A

13) B

14) C

15) A